LABORATORY SKILLS ASSESSMENT

Lab and Safety Skills

Using Laboratory Measuring Devices

Balance: Determining Mass

1.

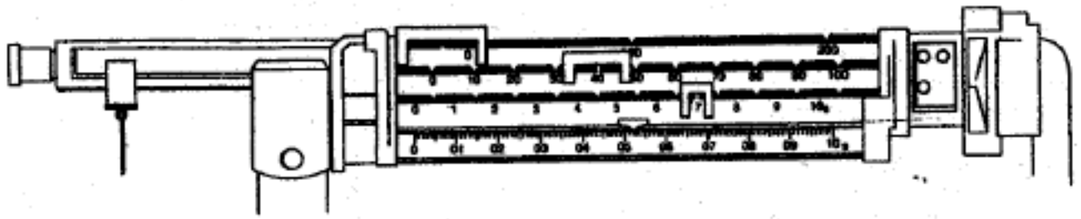

What mass is shown on each of these balances?

a. The mass of the object would be read as _____.

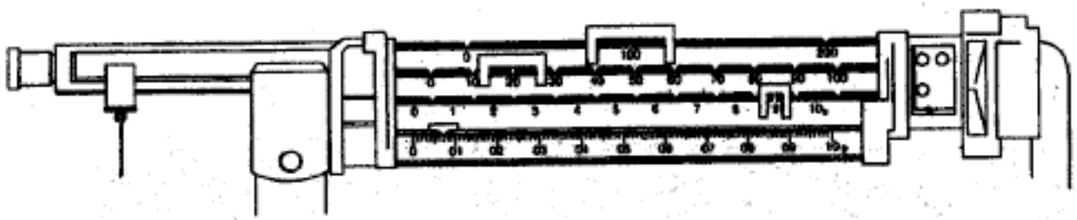

b. The mass of the object would be read as _____.

Metric Ruler: Determining Length

2.

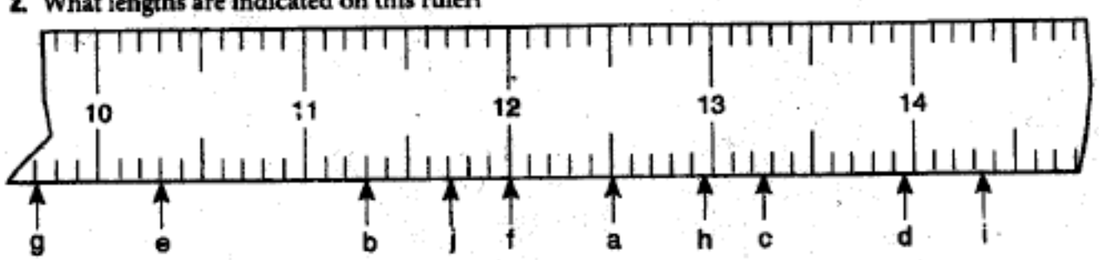

What lengths are indicated on this ruler?

a. _____ f. _____

b. _____ g. _____

c. _____ h. _____

d. _____ i. _____

Graduated Cylinder: Measuring Liquid Volume

3.

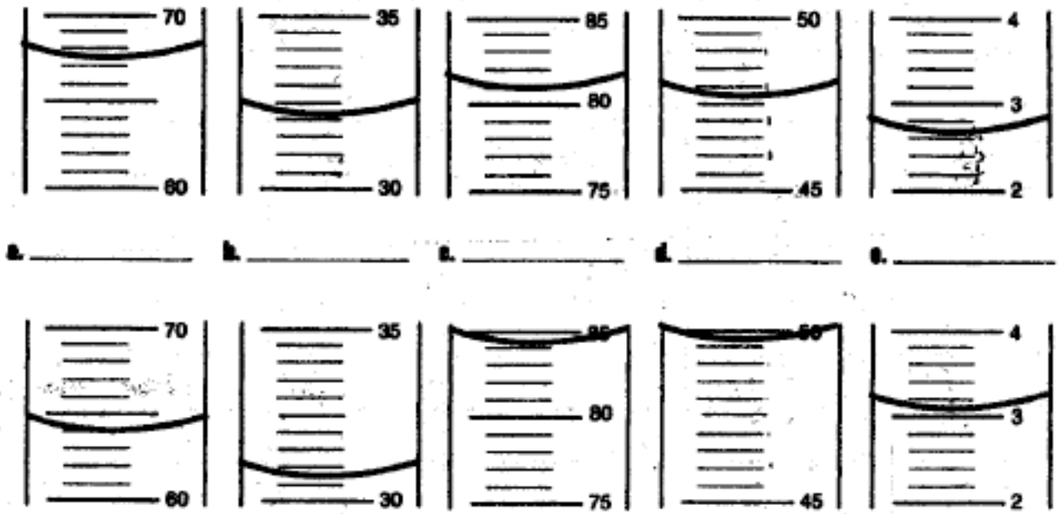

What volume is indicated on each of these graduated cylinders?

a. _____ b. _____ c. _____ d. _____ e. _____

f. _____ g. _____ h. _____ i. _____ j. _____

Thermometer: Measuring Temperature

4.

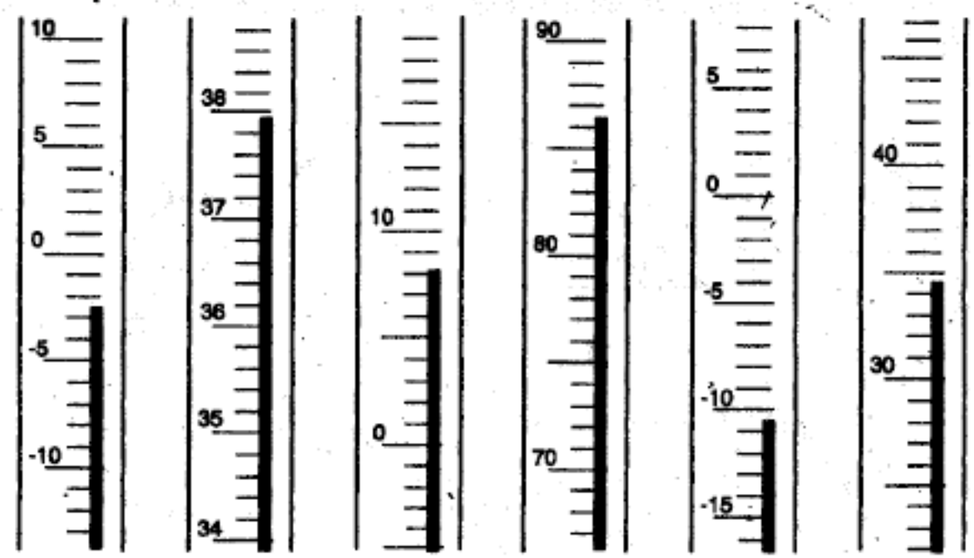

What temperature is indicated on each of these thermometers?

a. _____ b. _____ c. _____ d. _____ e. _____ f. _____